Name_____ Date_____

Adding

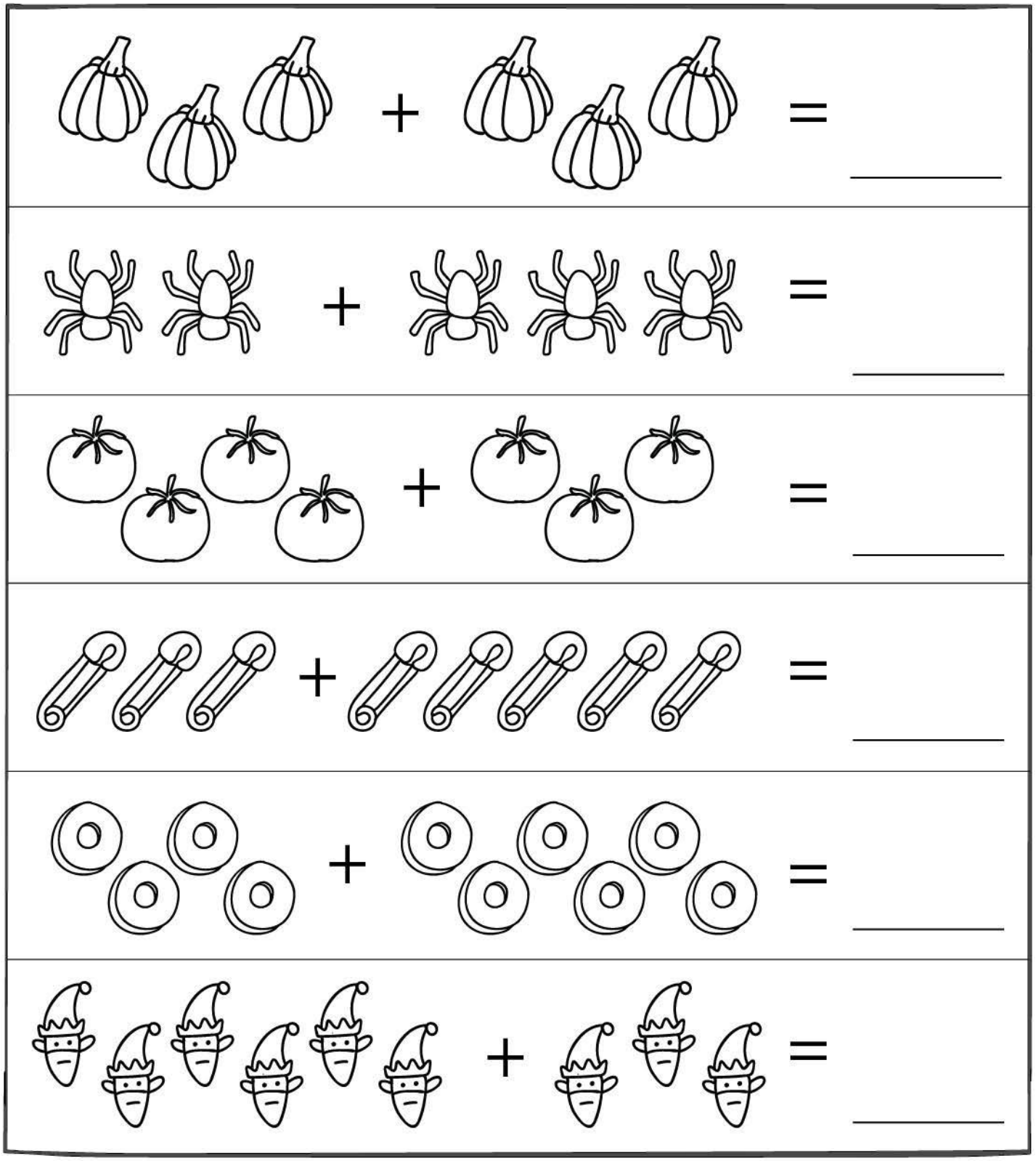

Count the two sets of objects on each line.
Write the sum (total number of objects) on the line.